CLOUD TUITION
COLLABORATIVE LEARNING

M3FDP1.1

Fractions of Shapes

Instructions: Write fractions for the shaded parts in the shapes below.

1	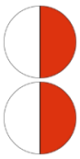	6	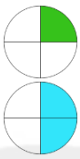	11	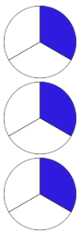
2	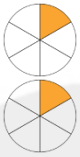	7	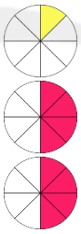	12	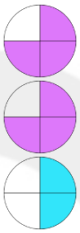
3	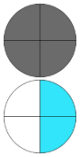	8	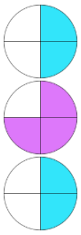	13	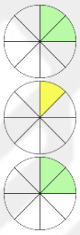
4	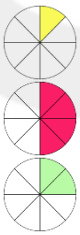	9	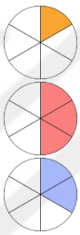	14	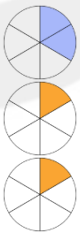
5	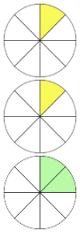	10	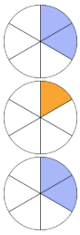	15	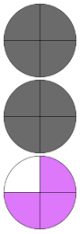

CLOUD TUITION
COLLABORATIVE LEARNING

M3FDP1.1

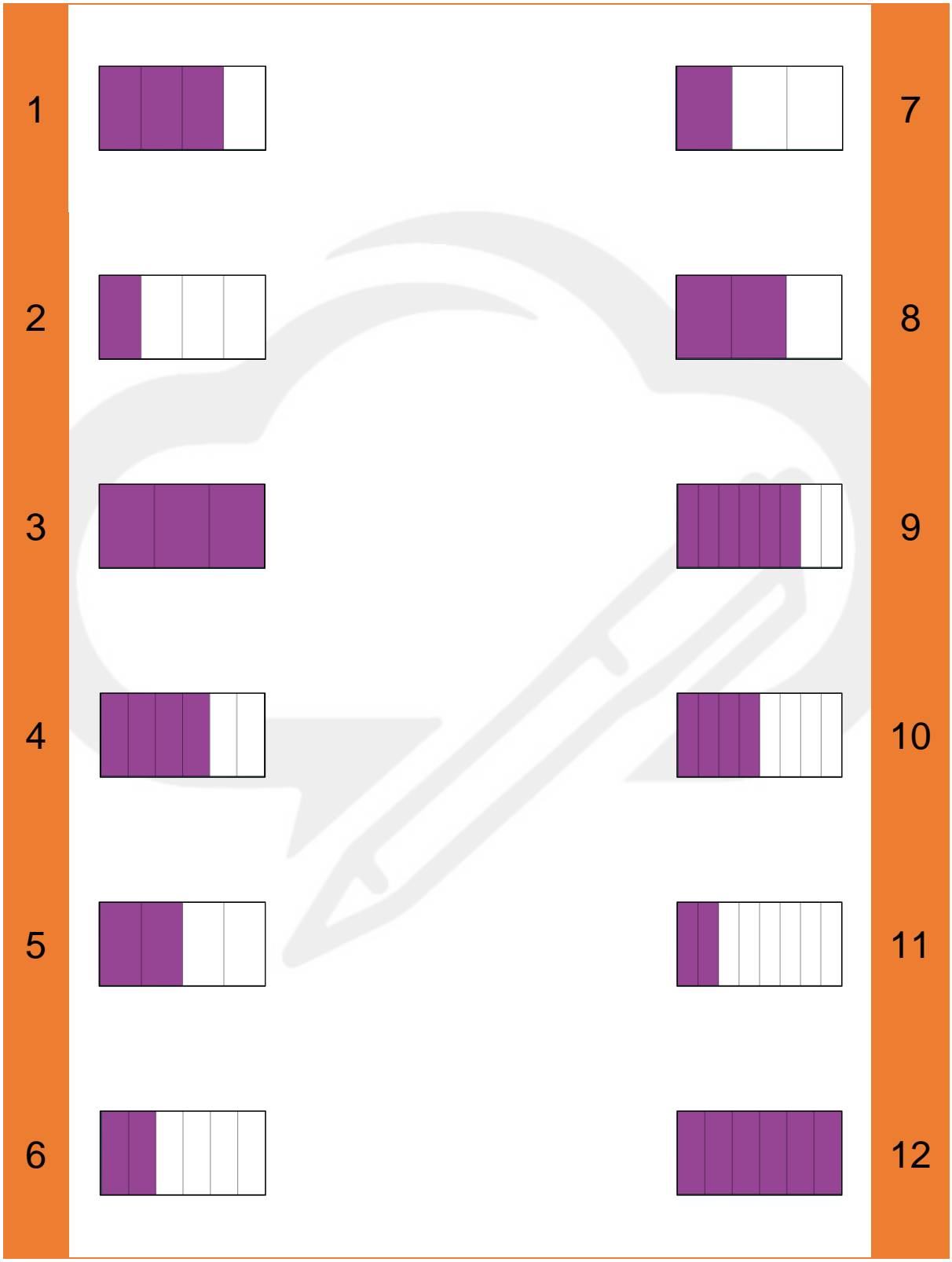

Instructions: Write the fractions next to the shapes then connect each shape to their equal match on the other side

CLOUD TUITION
COLLABORATIVE LEARNING

M3FDP1.2

Fractions of Shapes

Instructions: Write fractions for the shaded parts in the shapes below.

1	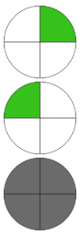	6	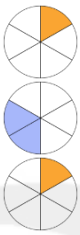	11	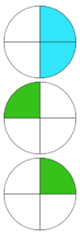
2	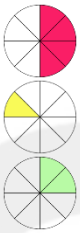	7	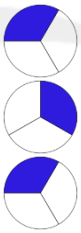	12	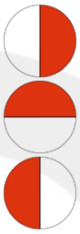
3	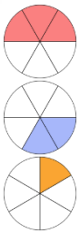	8	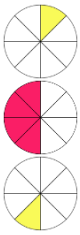	13	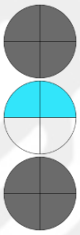
4	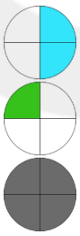	9	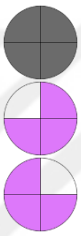	14	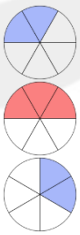
5	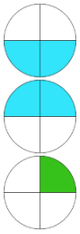	10	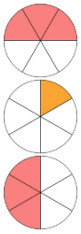	15	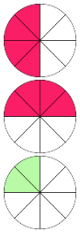

CLOUD TUITION
COLLABORATIVE LEARNING

M3FDP1.2

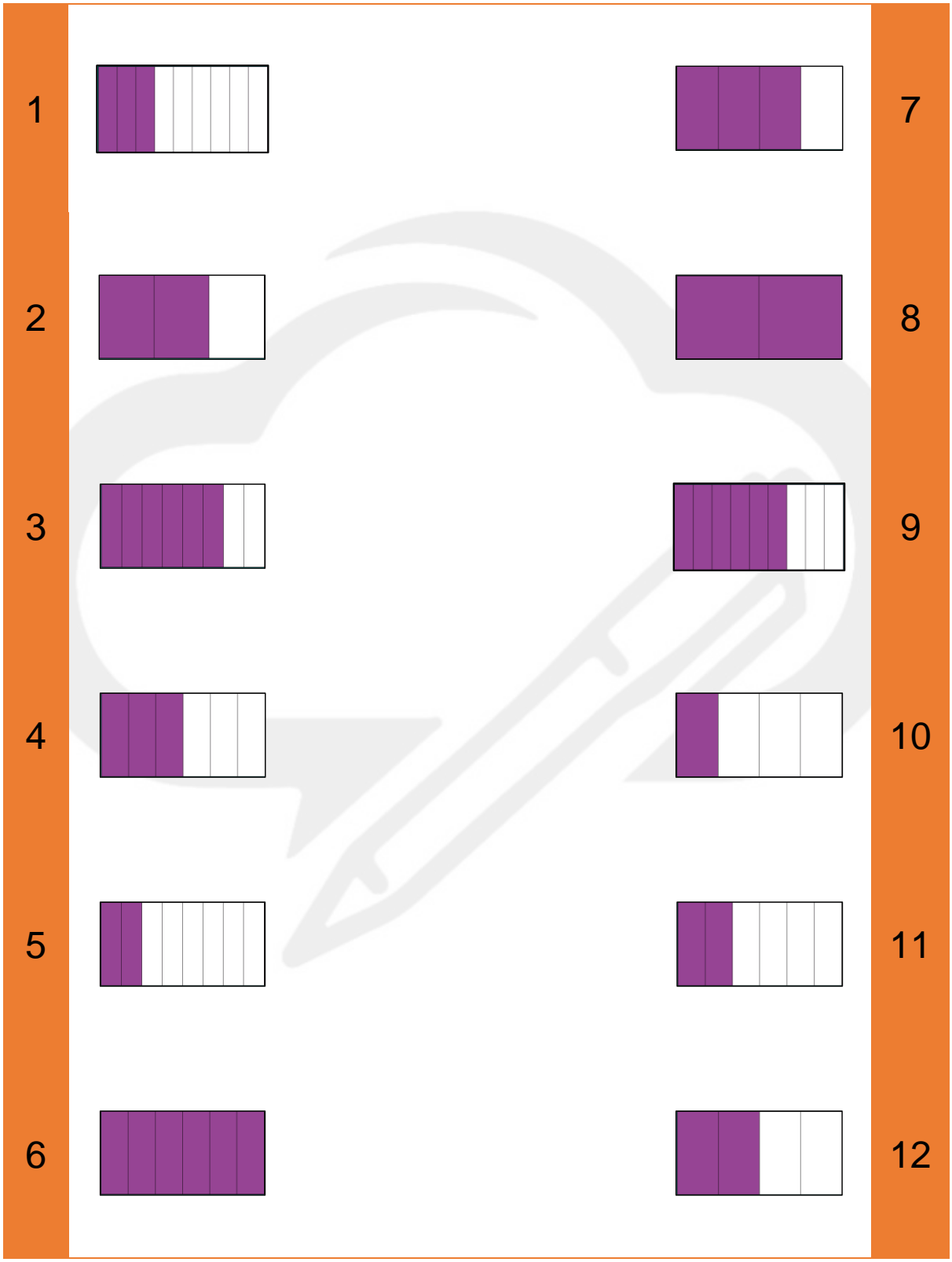

Instructions: Write the fractions next to the shapes then connect each shape to their equal match on the other side