CLOUD TUITION
COLLABORATIVE LEARNING

M2FDP2.1

Fractions of Groups

Instructions: For each group of objects, circle the correct number of items to match the fraction.

1	$\frac{1}{4}$	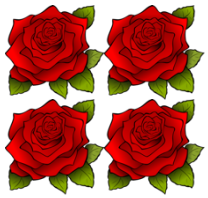	5	$\frac{1}{3}$	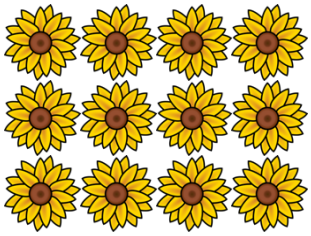
2	$\frac{3}{4}$	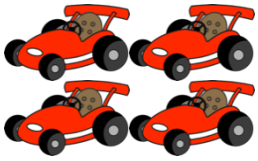	6	$\frac{1}{2}$	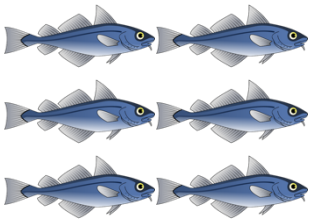
3	$\frac{2}{5}$	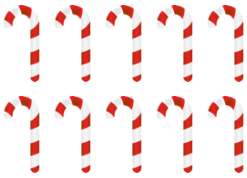	7	$\frac{3}{4}$	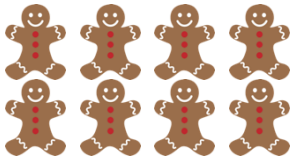
4	$\frac{4}{6}$	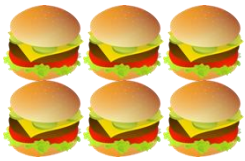	8	$\frac{3}{8}$	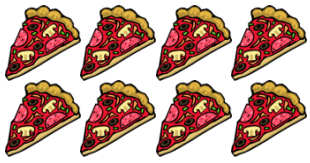

CLOUD TUITION
COLLABORATIVE LEARNING

M2FDP2.1

1	$\frac{1}{4}$	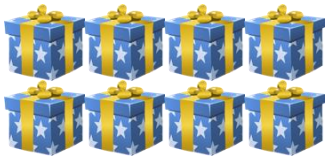	6	$\frac{1}{2}$	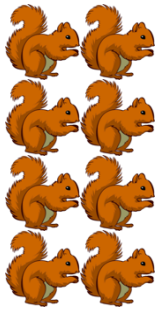
2	$\frac{3}{5}$	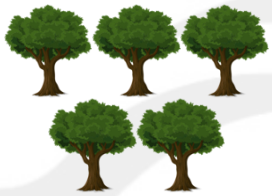	7	$\frac{6}{8}$	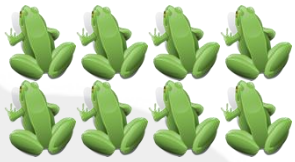
3	$\frac{1}{3}$	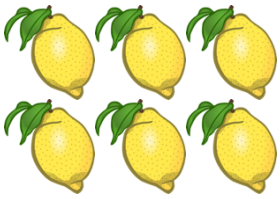	8	$\frac{2}{5}$	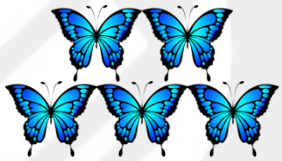
4	$\frac{4}{5}$	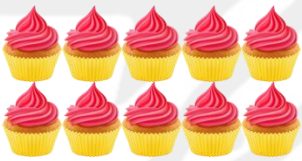	9	$\frac{2}{3}$	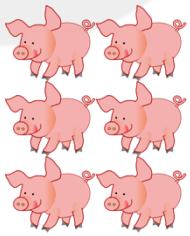
5	$\frac{1}{6}$	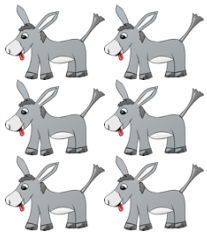	10	$\frac{1}{2}$	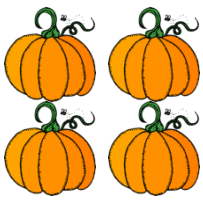

CLOUD TUITION
COLLABORATIVE LEARNING

M2FDP2.2

Fractions of Groups

Instructions: For each group of objects, circle the correct number of items to match the fraction.

1	$\frac{1}{6}$	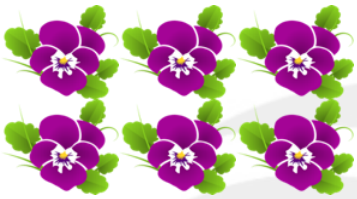	5	$\frac{2}{3}$	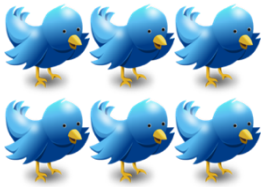
2	$\frac{3}{4}$	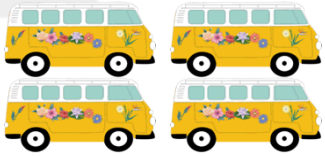	6	$\frac{1}{2}$	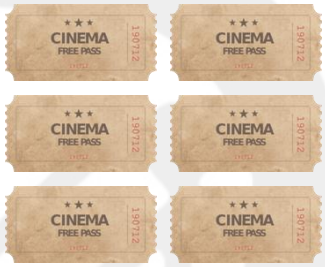
3	$\frac{3}{4}$	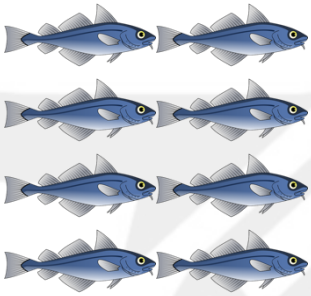	7	$\frac{5}{6}$	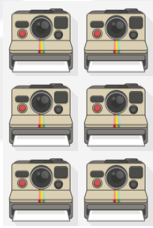
4	$\frac{4}{5}$	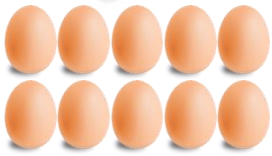	8	$\frac{1}{4}$	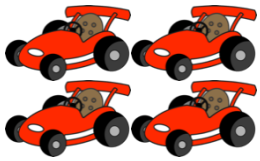

CLOUD TUITION
COLLABORATIVE LEARNING

M2FDP2.2

1	$\frac{1}{3}$	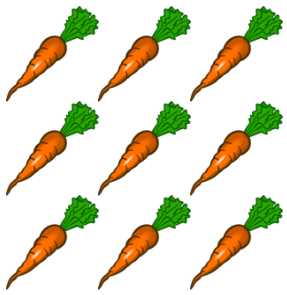	6	$\frac{1}{2}$	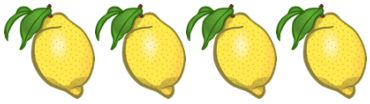
2	$\frac{4}{4}$	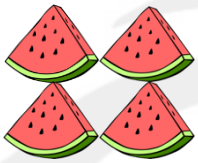	7	$\frac{6}{7}$	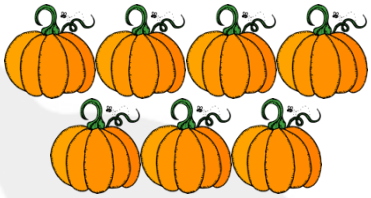
3	$\frac{2}{6}$	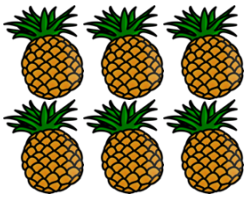	8	$\frac{2}{9}$	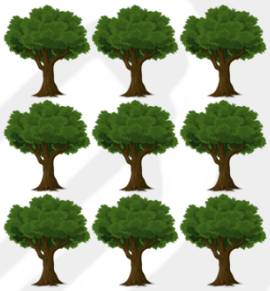
4	$\frac{4}{5}$	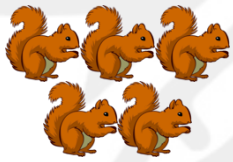	9	$\frac{2}{3}$	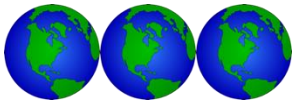
5	$\frac{3}{7}$	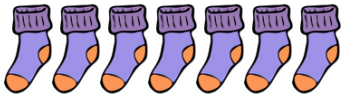	10	$\frac{1}{2}$	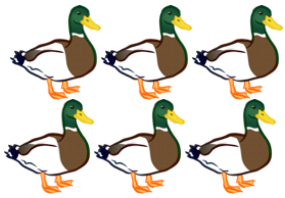