CLOUD TUITION
COLLABORATIVE LEARNING

M4FDP5.1

Improper & Mixed Fractions

Instructions: Write the fractions below. Simplify all mixed fractions.
Note: Mixed fractions are whole numbers mixed with fractions.

		Improper	Mixed
1	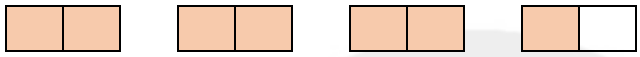	$\frac{7}{2}$	$3\frac{1}{2}$
2	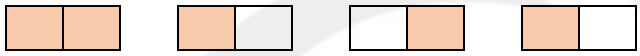		
3	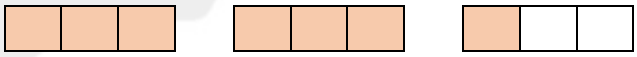		
4	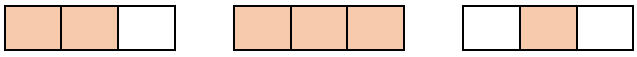		
5	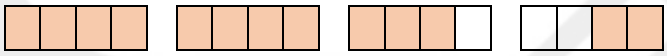		
6	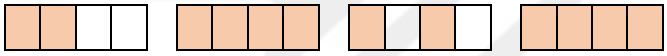		
7	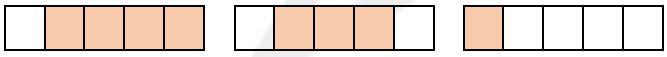		
8	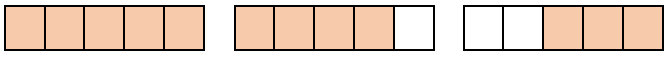		

CLOUD TUITION
COLLABORATIVE LEARNING

M4FDP5.1

		Improper	Mixed
1	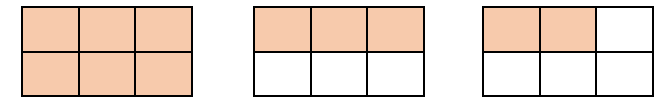		
2	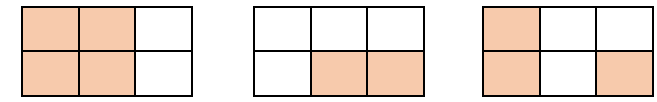		
3	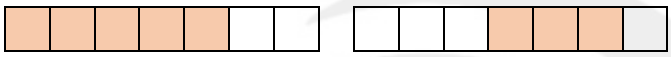		
4	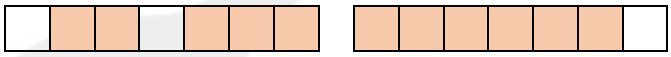		
5	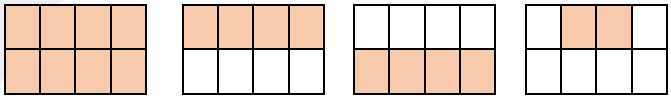		
6	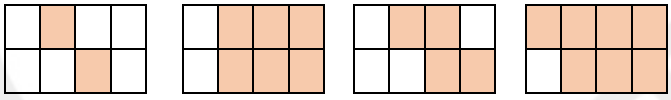		
7	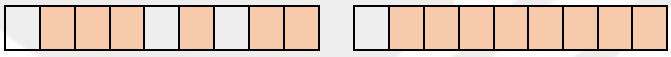		
8	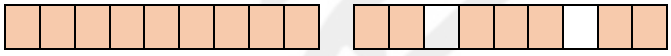		
9	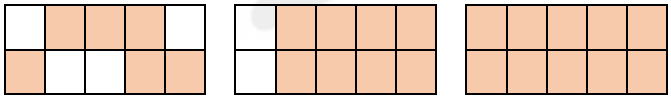		
10	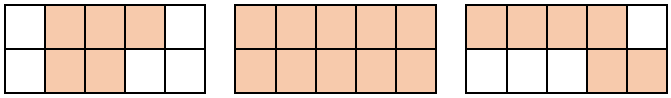		

CLOUD TUITION
COLLABORATIVE LEARNING

M4FDP5.2

Improper & Mixed Fractions

Instructions: Write the fractions below. Simplify all mixed fractions.
Note: Mixed fractions are whole numbers mixed with fractions.

		Improper	Mixed
1	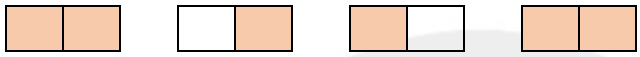		
2	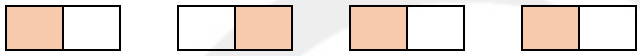		
3	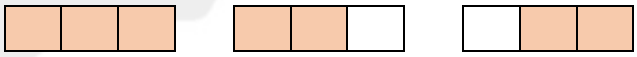		
4	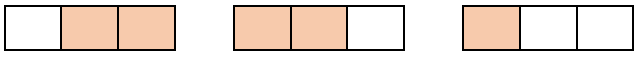		
5	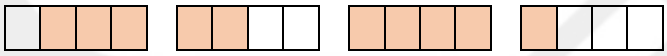		
6	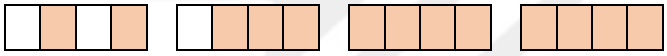		
7	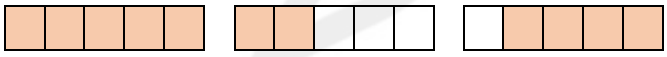		
8	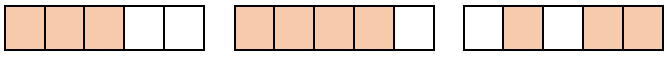		

CLOUD TUITION
COLLABORATIVE LEARNING

M4FDP5.2

		Improper	Mixed
1	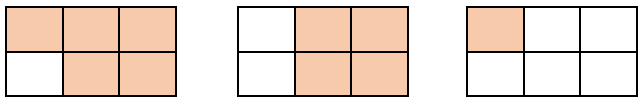		
2	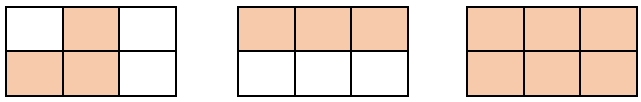		
3	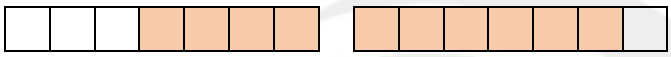		
4	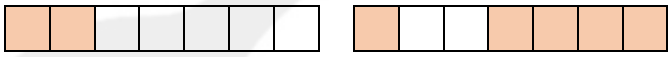		
5	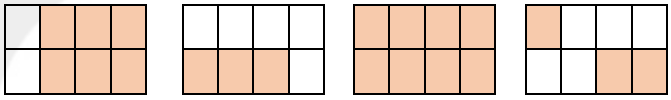		
6	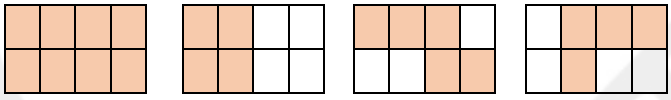		
7	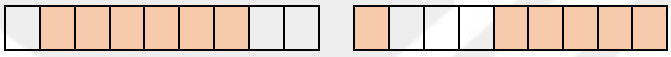		
8	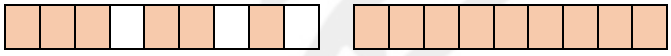		
9	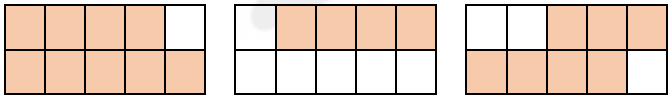		
10	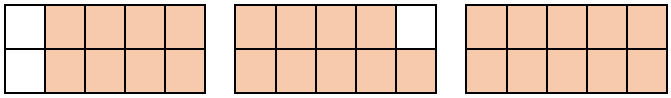		